DIGITAL TIME

1. Write the time shown on these digital clocks using a.m. or p.m.

(a)	(b)	(c)	(d)
09:00	14:25	10:05	07:22
(e)	**(f)**	**(g)**	**(h)**
20:37	18:42	01:12	22:58

2. Write the digital time on the clock faces.

(a)	(b)	(c)	(d)
7.23 a.m.	4.18 a.m.	10.45 p.m.	9.37 a.m.
(e)	**(f)**	**(g)**	**(h)**
12.09 p.m.	1.25 p.m.	3.52 a.m.	6.40 p.m.

CHALLENGE

Write the digital times for each of these.

(a) five forty-three _____ (b) ten thirty-one _____ (c) one twenty-two _____